ORDER NUMBERS

GET READY

White Rose Maths

1)

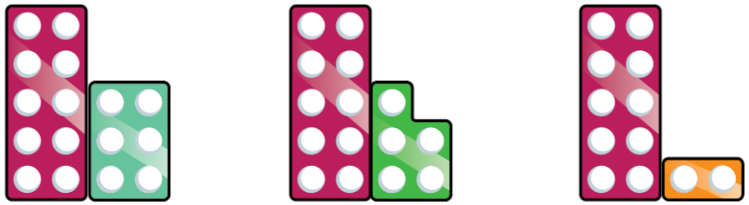

These are placed in order from

_____to _____

2) What number is this? eighteen

3) What number is missing? 13, ____, 15

4)

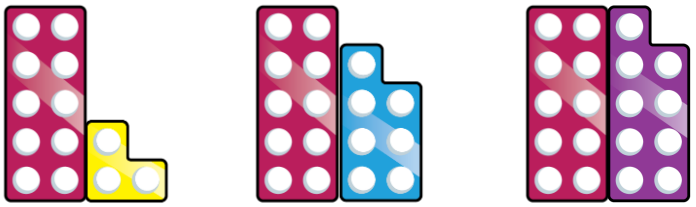

These are placed in order from

_____ to _____

1)

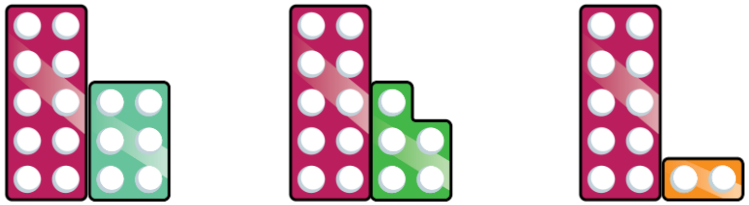

These are placed in order from

greatest to least

2) What number is this? eighteen 18

3) What number is missing? 13, 14, 15

4)

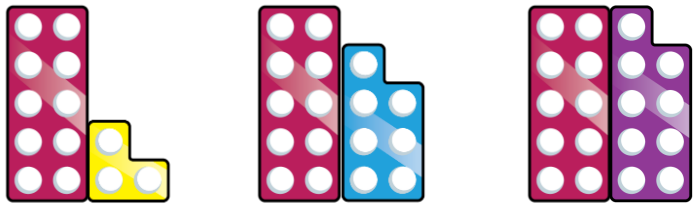

These are placed in order from

least to greatest

LET'S LEARN

Order numbers

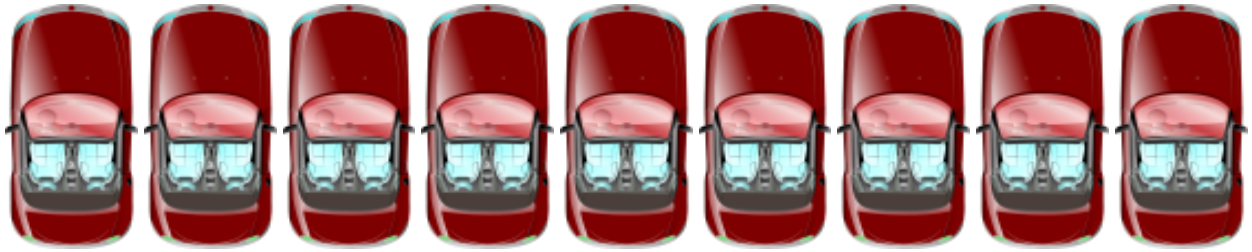

9

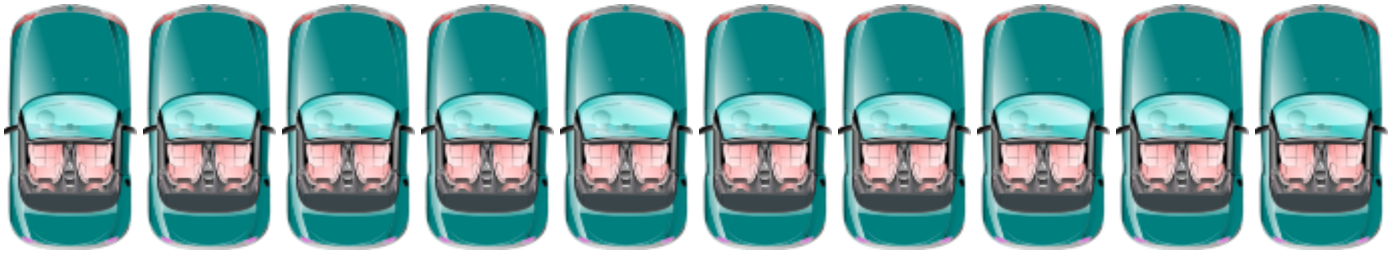

10

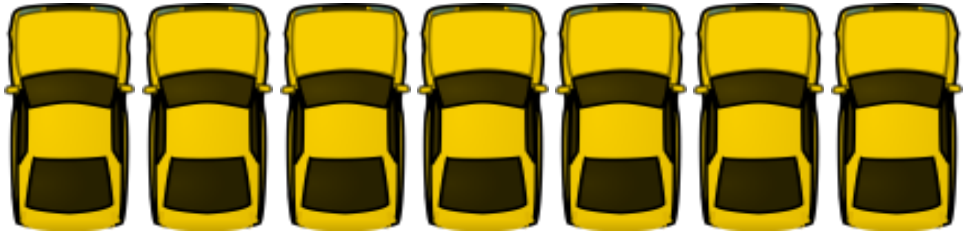

7

Start with the greatest

10, 9, 7

Have a think

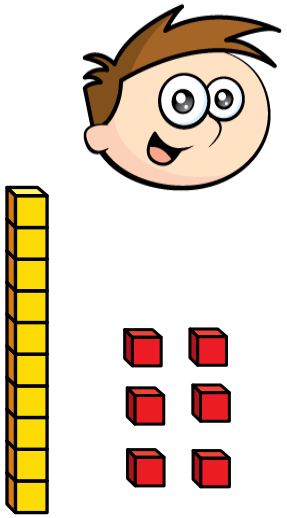

16

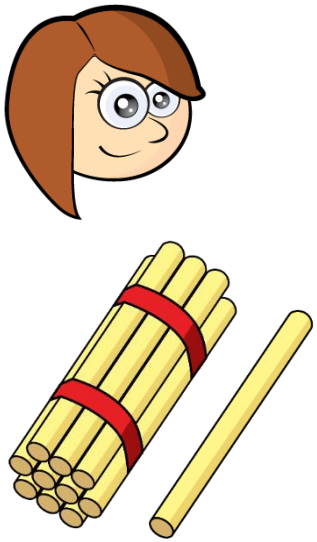

11

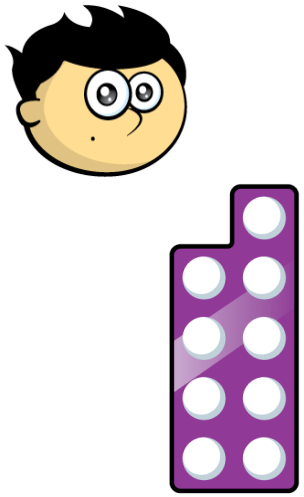

9

How did they order these?

Greatest to least

Least to greatest

YOUR TURN

Have a go at questions 1 and 2 on the worksheet

Pick a card

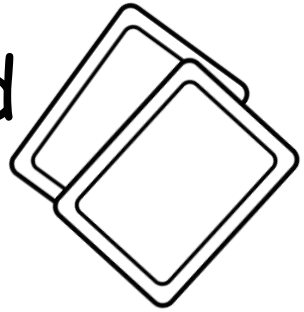

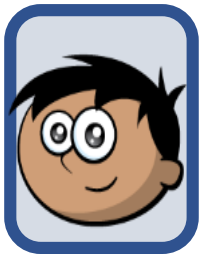

Amir

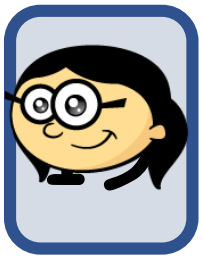

Annie

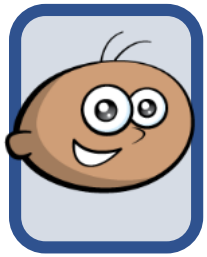

Tommy

Place the cards in order from greatest to smallest

Pick a card

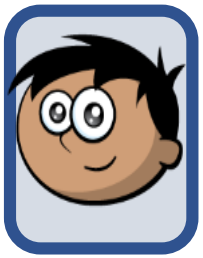

Amir

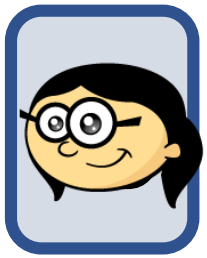

Annie

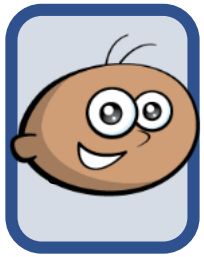

Tommy

Place the cards in order from smallest to greatest

Have a think

Play greatest to smallest!

Can you place 3 cards in order?

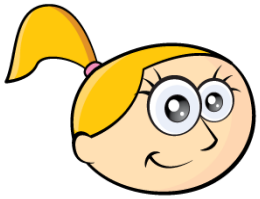

Can you place 4 cards in order?

It is 20, 18, 15

Have a think

Play smallest to greatest!

Can you place 3 cards in order?

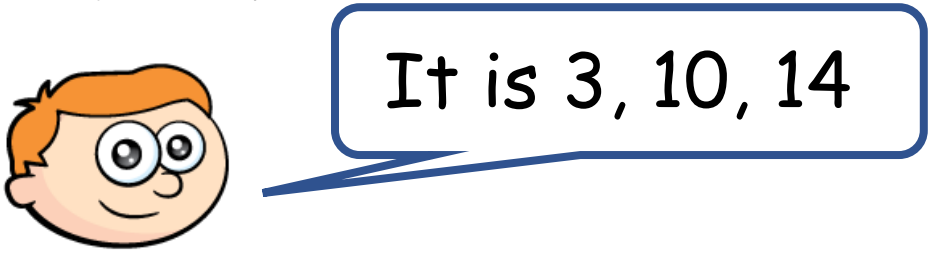

Can you place 4 cards in order?

YOUR TURN

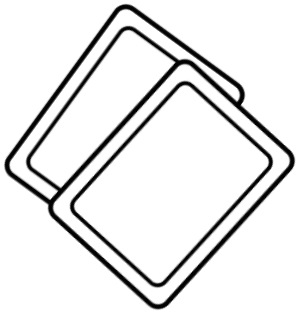

Have a go at questions 3 and 4 on the worksheet

Have a think

Pick 2 cards.
What could go in the middle?

16 ? 19

Draw a picture and write a number that *could* go in the middle.

YOUR TURN

Have a go at question 6 on the worksheet