ORDER GROUPS OF OBJECTS

GET READY

White Rose Maths

1) 1 ten and 3 ones _____ 16

2) 2 tens and 0 ones _____ 20

3) What is one more than ten? ___

4) Which is greater?

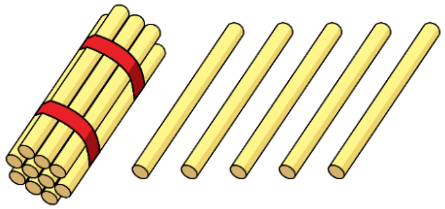

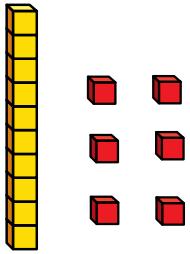

1) 1 ten and 3 ones is less than 16

2) 2 tens and 0 ones is equal to 20

3) What is one more than ten? 11

4) Which is greater?

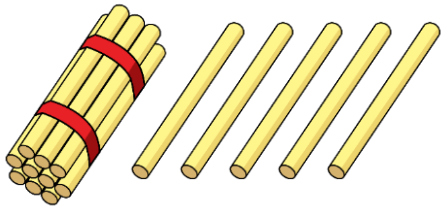

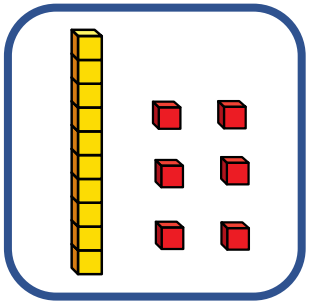

LET'S LEARN

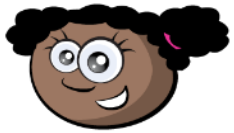

Who has the most letters in their name?

Whitney

7

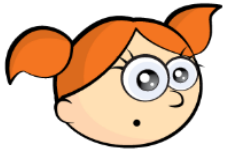

Alex

4

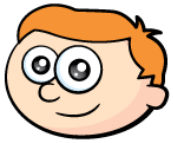

Ron

3

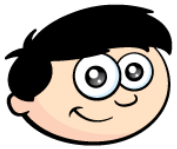

Dexter

6

Who has the least letters in their name?

How many letters are in your name?

Order groups

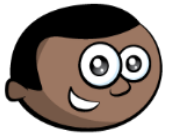

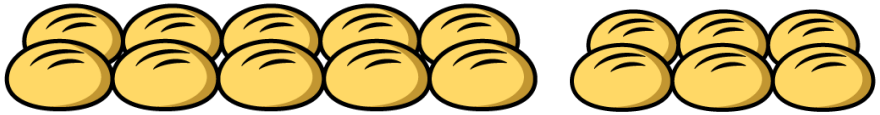

Mo

16

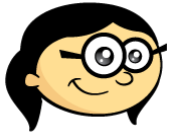

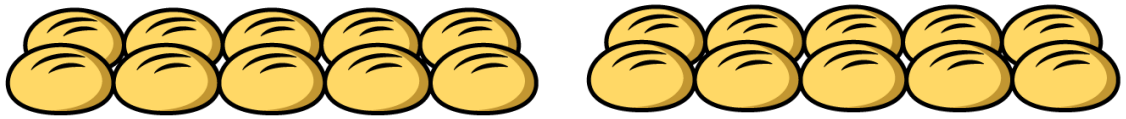

Annie

20

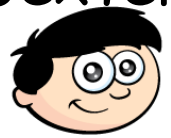

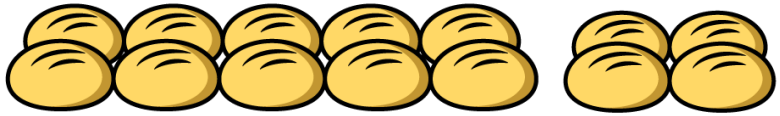

Dexter

14

Who has the most rolls?

Who has the least rolls?

Have a think

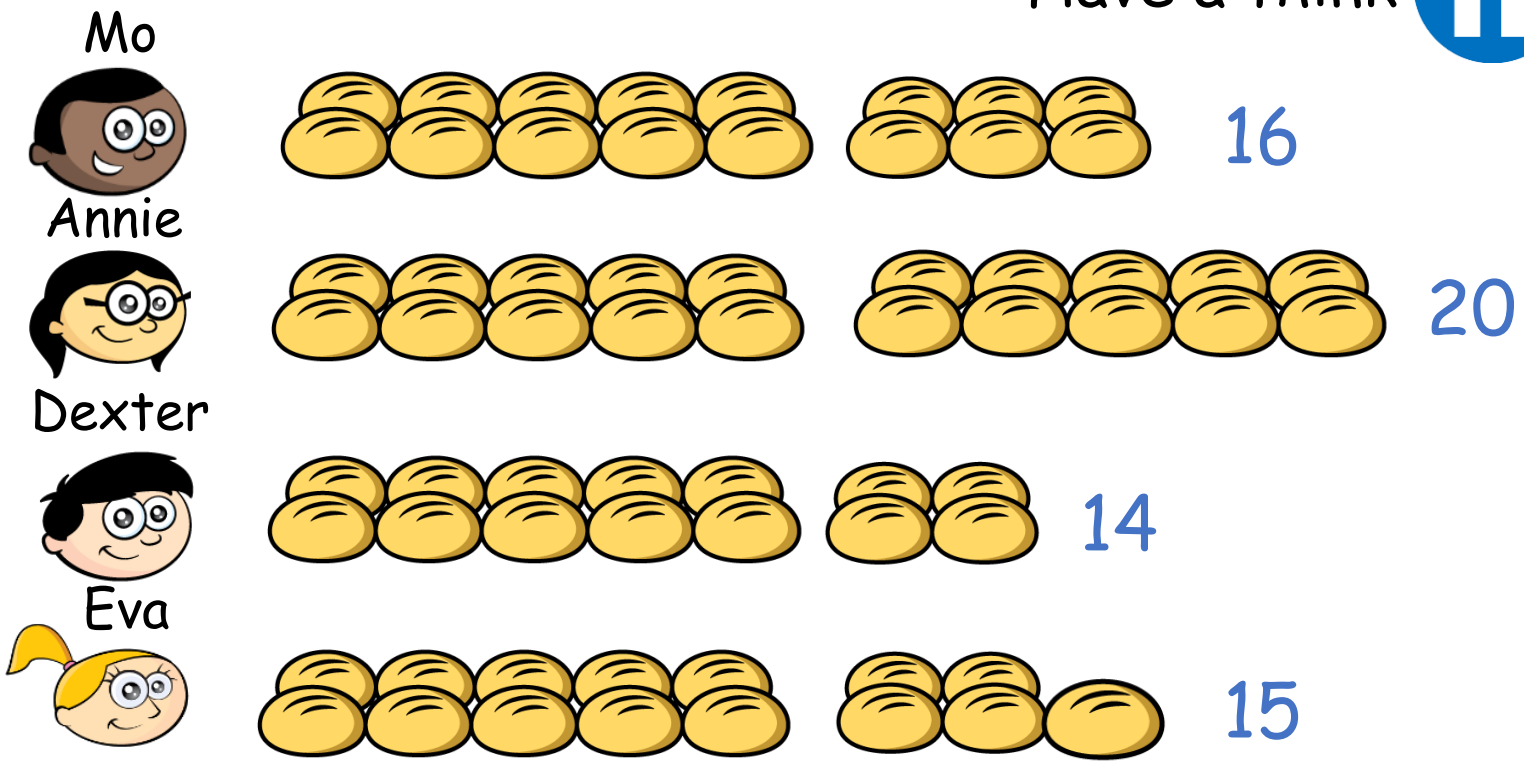

Eva brought in more rolls than Dexter, but fewer than Mo.

How many rolls did Eva bring?

YOUR TURN

Have a go at question 1 on the worksheet

Place the objects in order

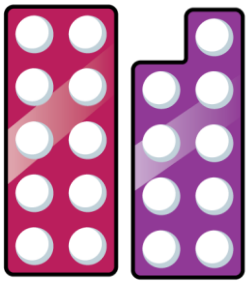

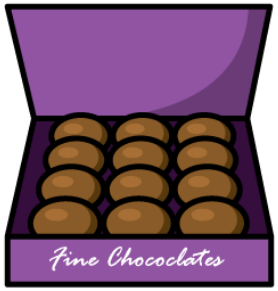

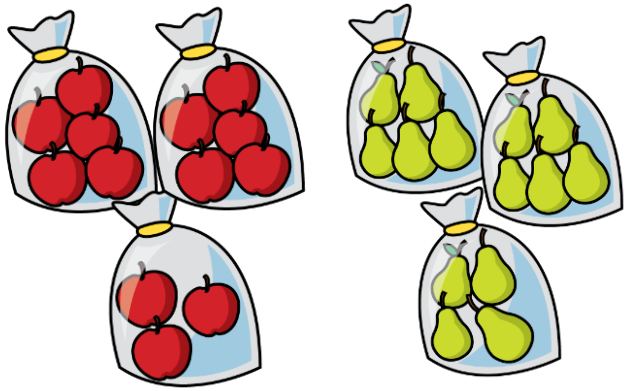

Least → Greatest

Have a think

Place the objects in order

Greatest → Smallest

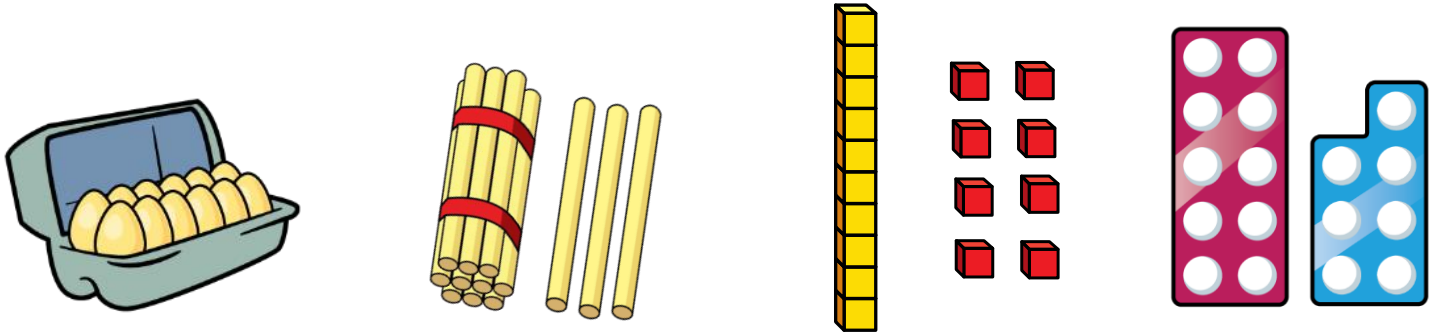

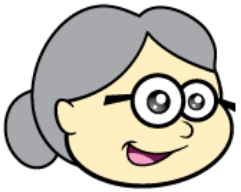

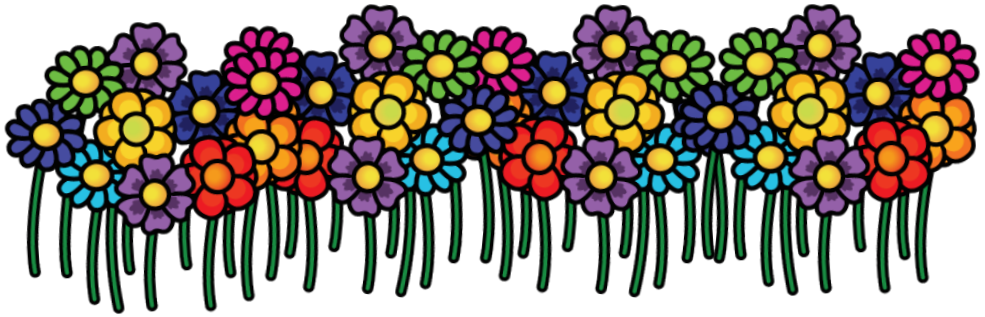

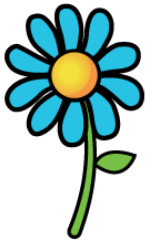

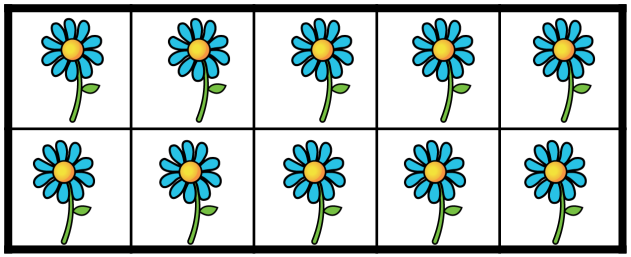

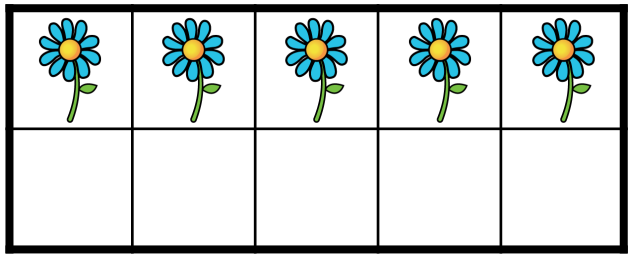

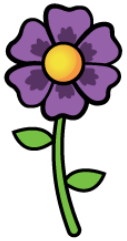

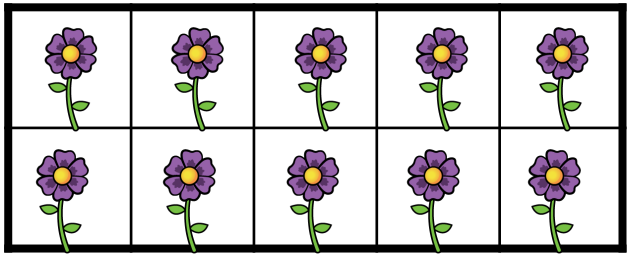

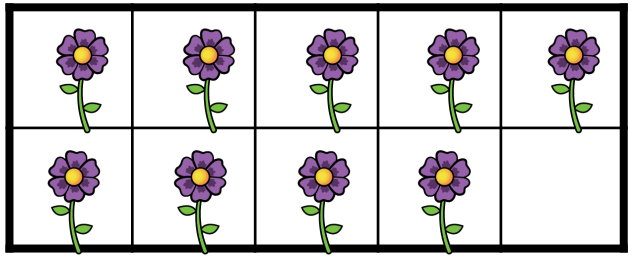

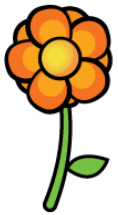

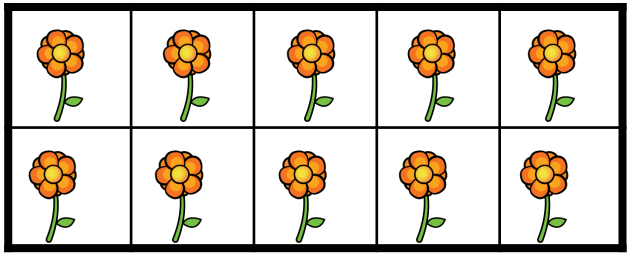

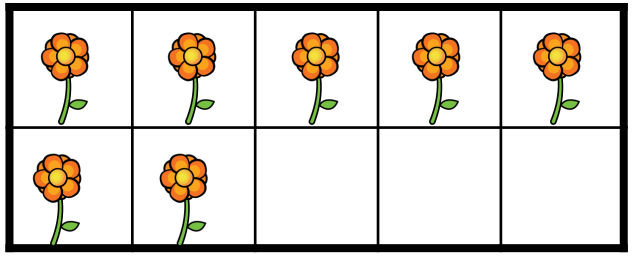

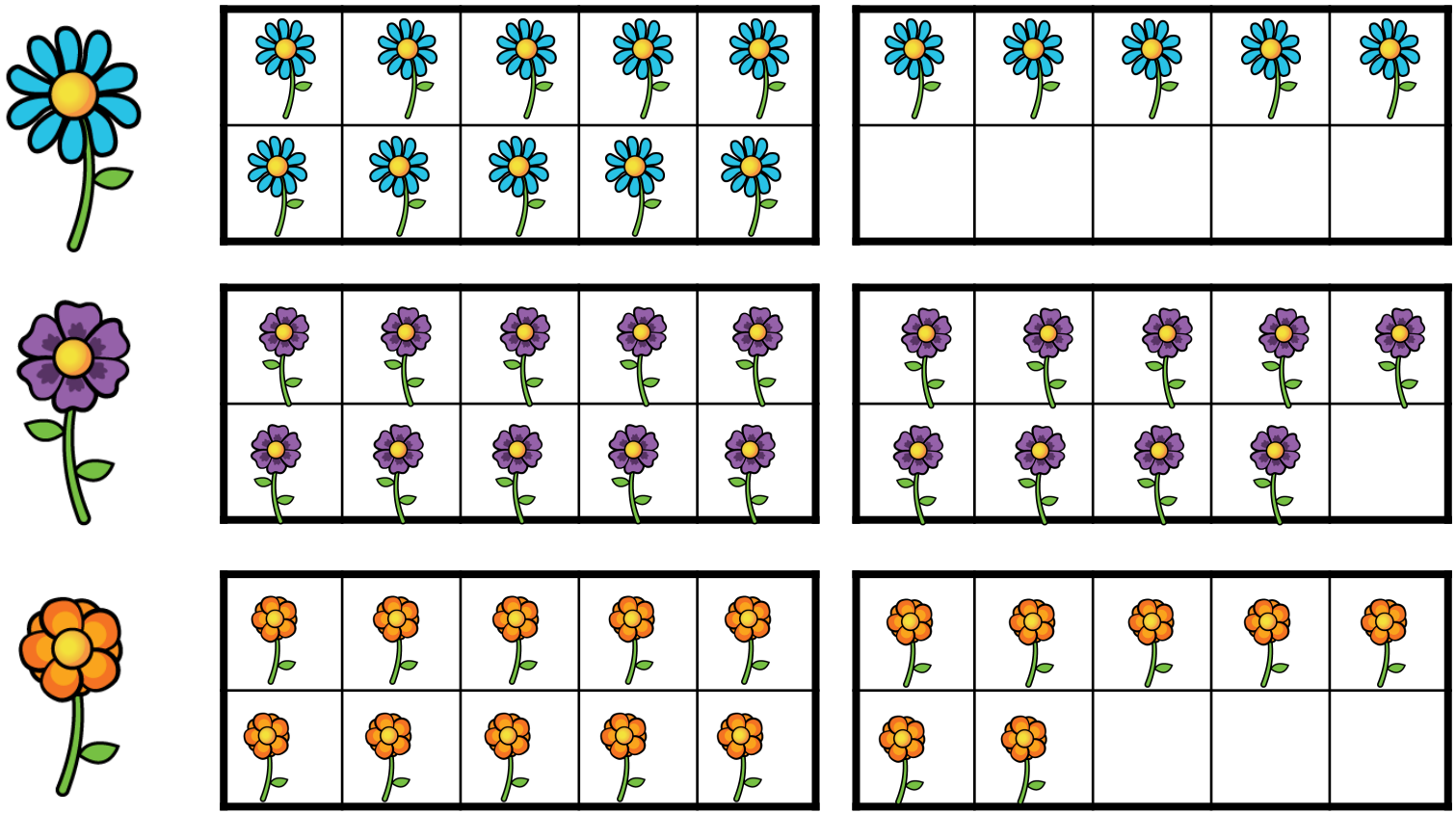

Place them in order from greatest to least.

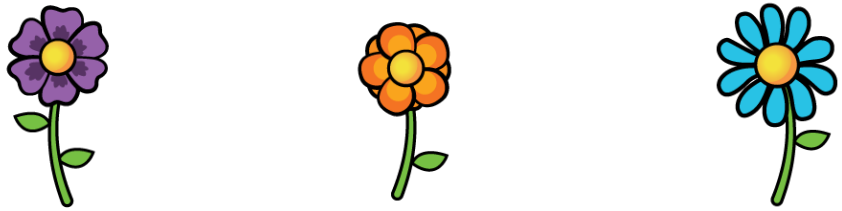

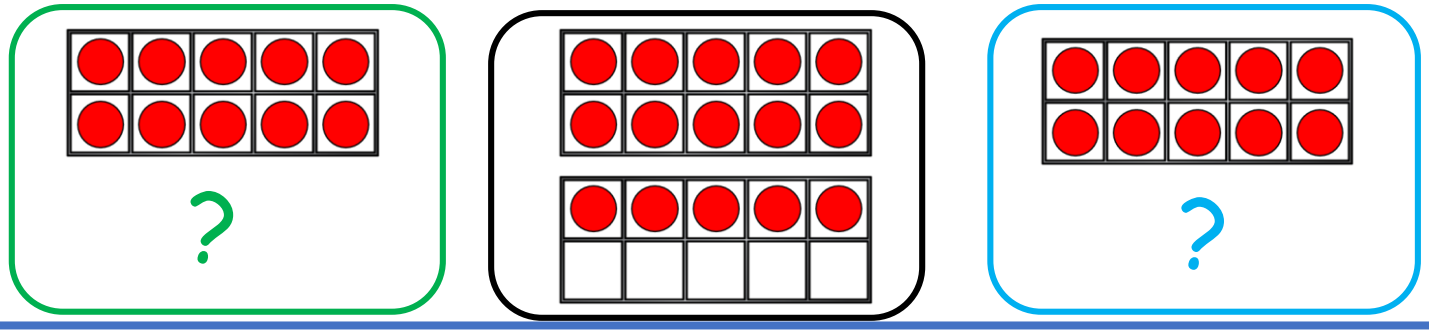

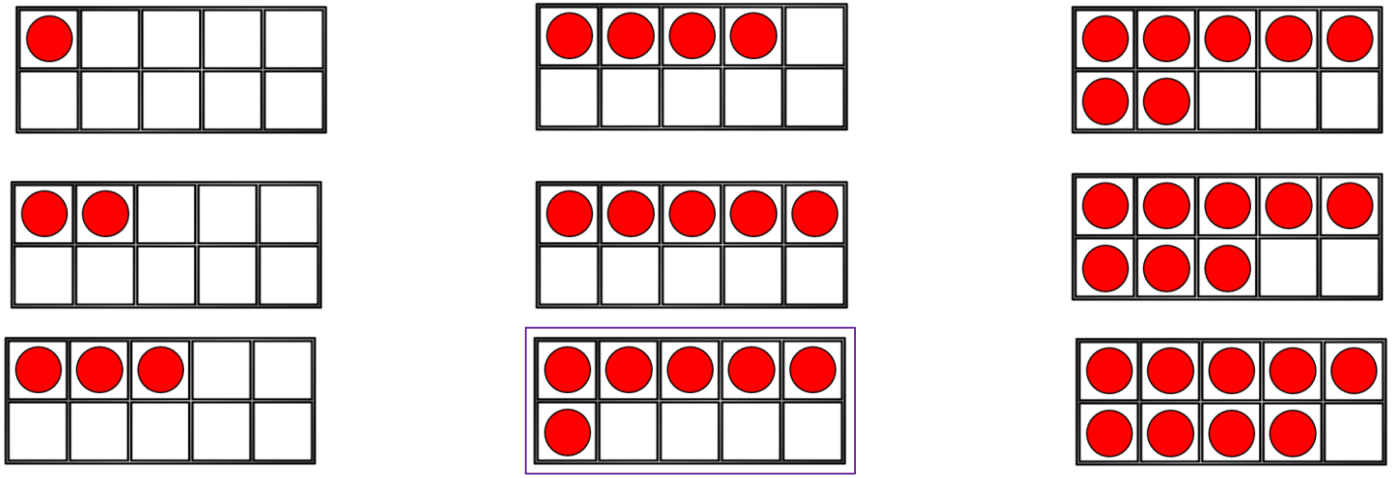

Have a think

What could you build to show greatest to least?

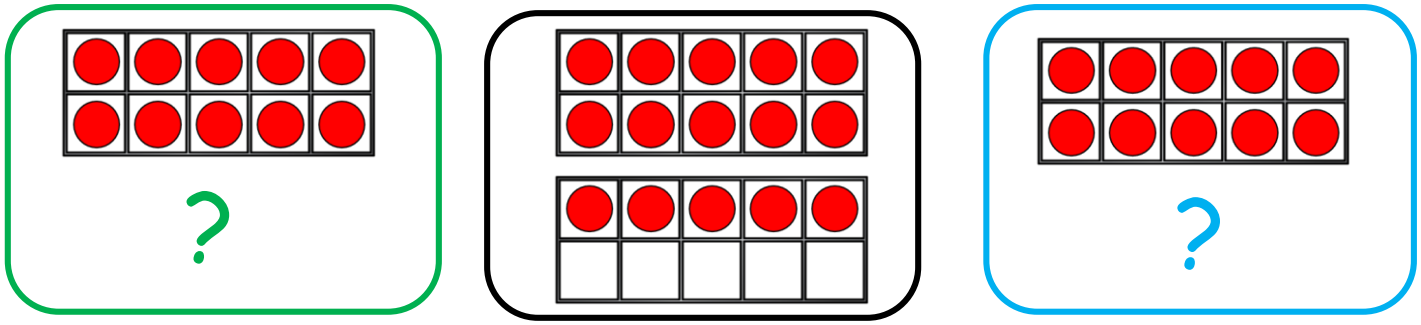

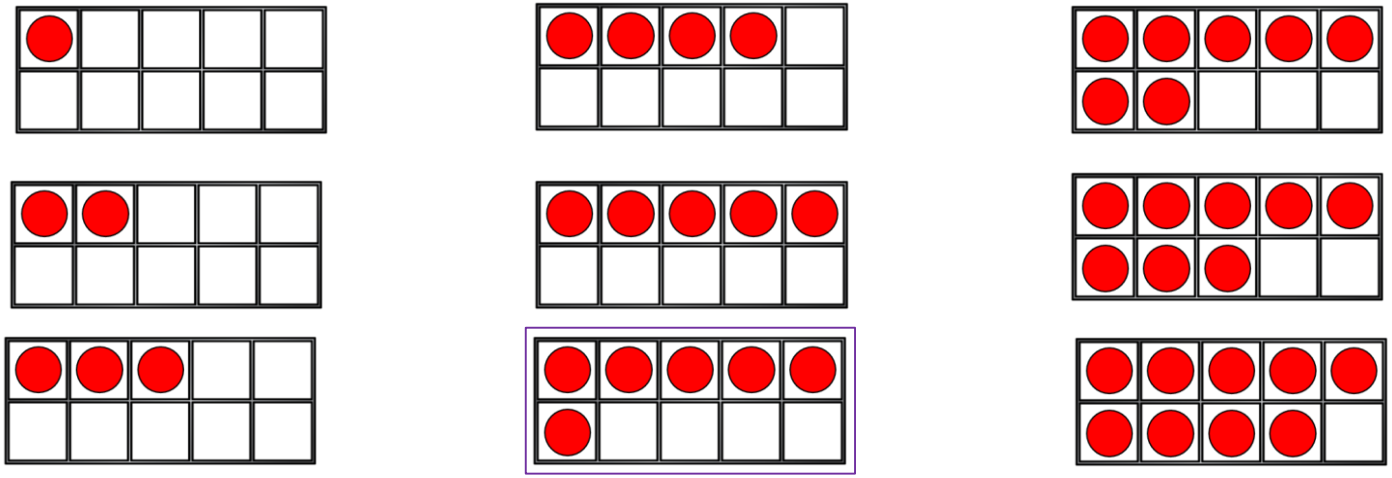

Have a think

What could you build to show greatest to least?

YOUR TURN

Have a go at question 2 on the worksheet